Dessine des fleurs pour en avoir 4 dans chaque case puis écris le chiffre qui manque pour avoir 4.

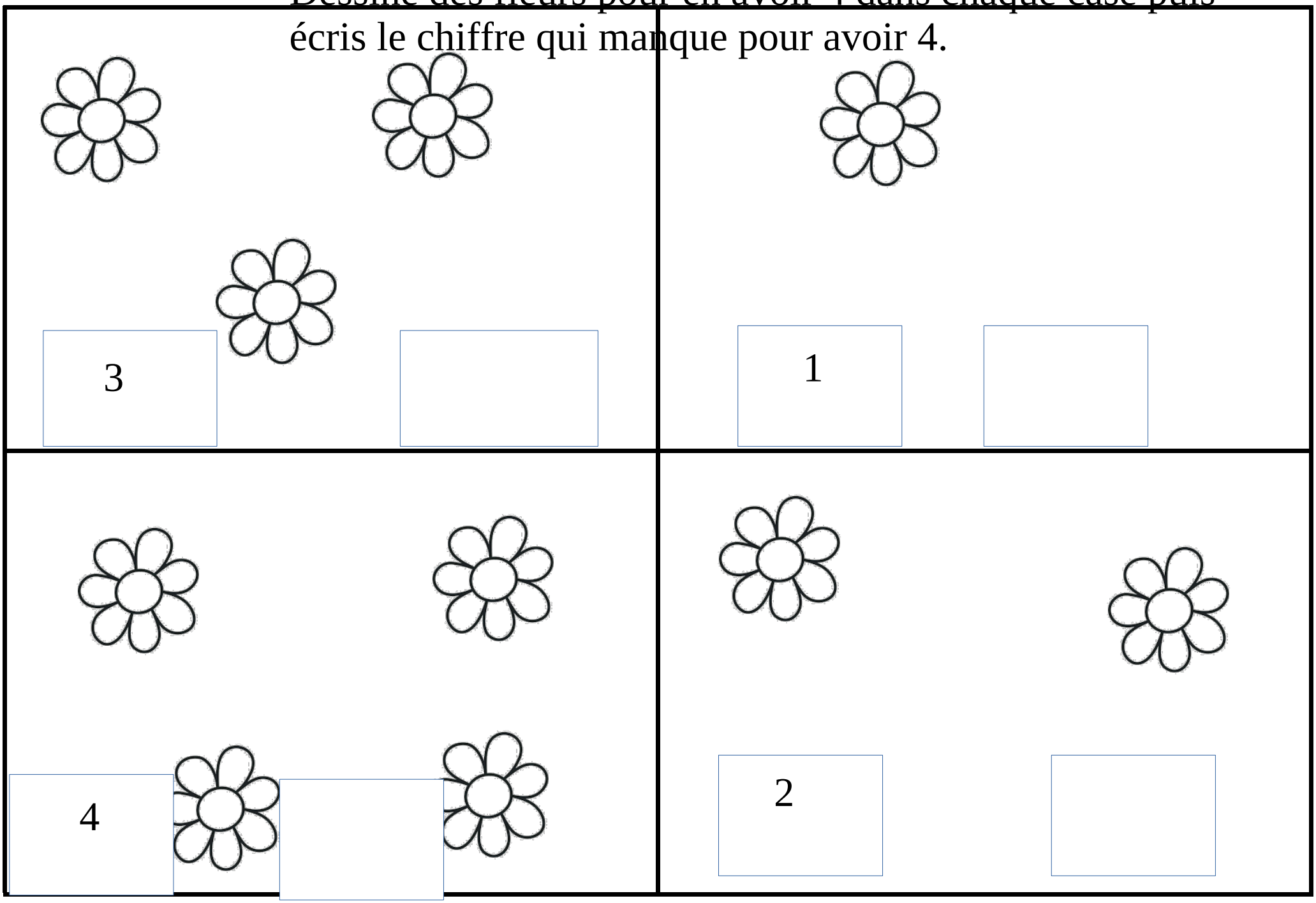